1. **Nomenclature:** (15 points)
Give an acceptable IUPAC name for each of the following compounds. Be sure to indicate the **stereochemistry** where appropriate.

1.

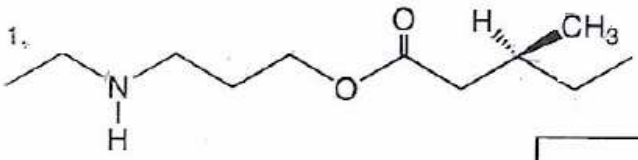

2.

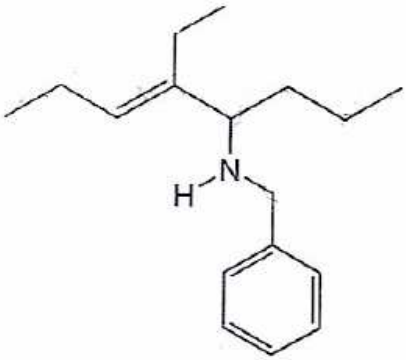

3.

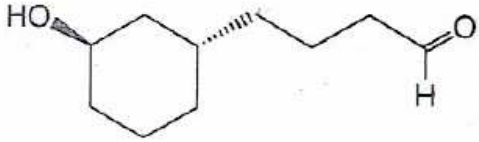

. **Reactions**: Total = 40 points, 8 points each

Please provide the reagents or major product in the answer box. Be sure your drawing indicates **stereochemistry** if applicable. Partial credit is awarded only when intermediate products in a multi-step reaction are shown below the reaction.

1.

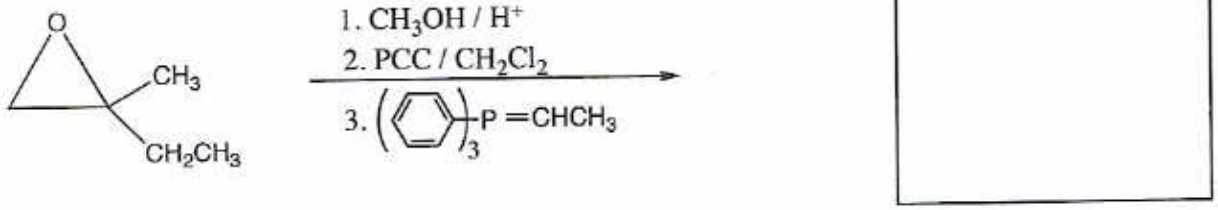

2.

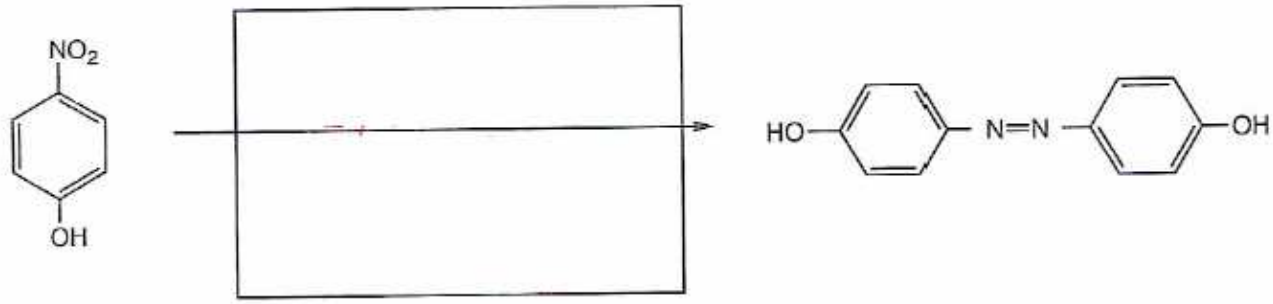

3.

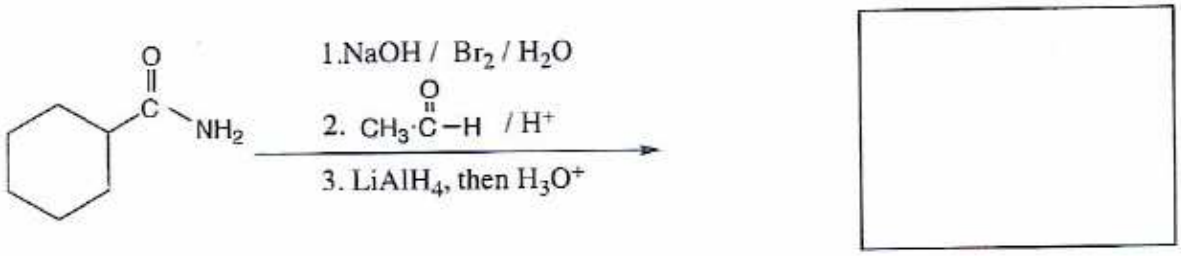

4. 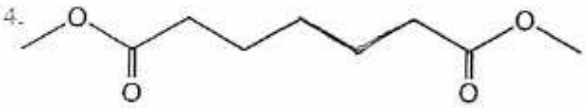

1. NaOEt / EtOH
2. CH_3CH_2Br
3. H_3O^+ / HEAT

5. 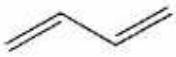

1. H_3O^+ / 0°C
2. PCC / CH_2Cl_2
3. 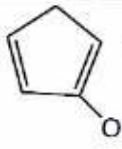 / heat

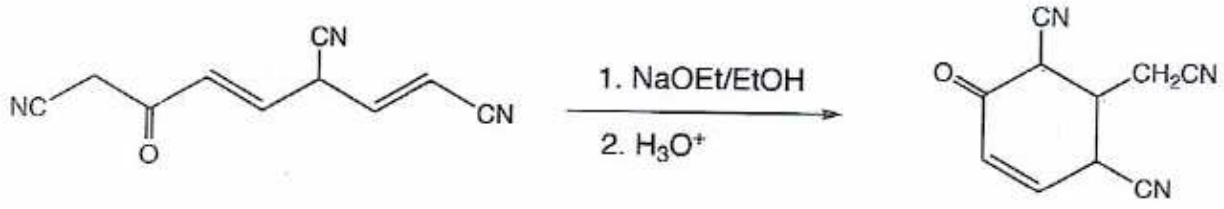

. **Mechanism**: (15 points)

Provide a clear mechanism to explain the formation of the product. Use curved arrows to indicate "electron flow". Remember to show only one step at a time. **Show all intermediates and all formal charges. When more than one resonance contributor may be drawn, be sure to draw the most stable contributor.**

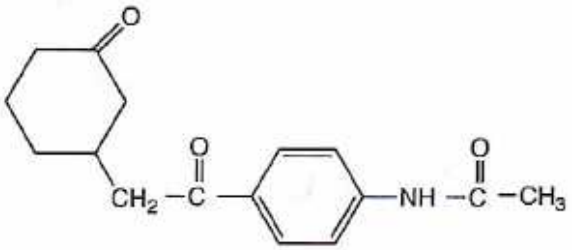

. **Synthesis**: 15 Points

Synthesize the molecule below using any of the following reagents: benzene, cyclohexane, any alkanes, alkenes, or alcohols of **three carbons** or less, any inorganic reagents, any oxidizing or reducing agents, and any peroxyacids.

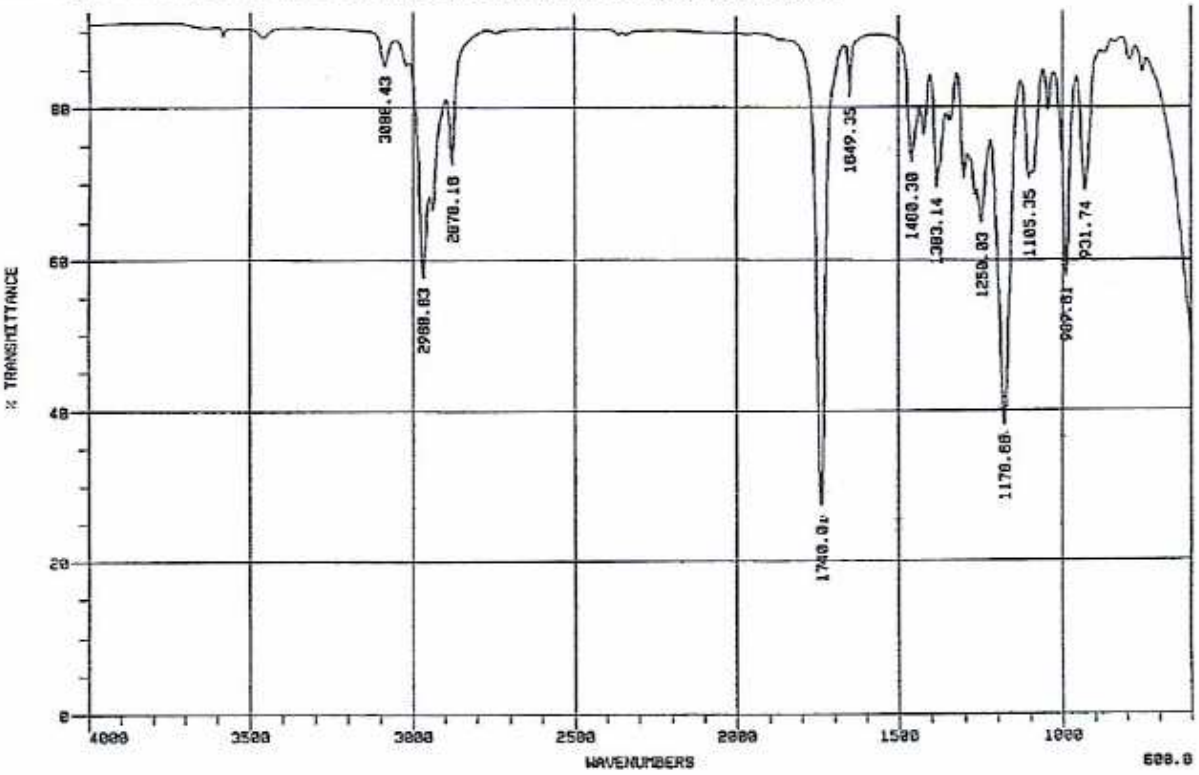

. **Spectroscopy:** 15 Points

A compound with the formula $C_7H_{12}O_2$ exhibits the IR, ^1H NMR and proton decoupled ^{13}C NMR spectra shown below. Please identify this compound and draw the structure in the box provided below.

answer:

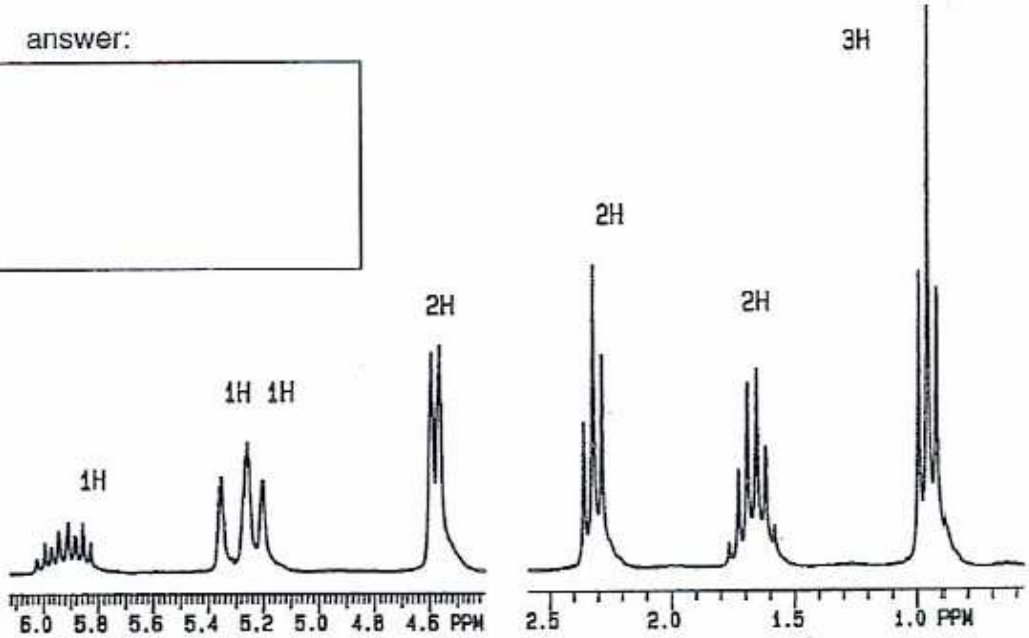

Proton NMR

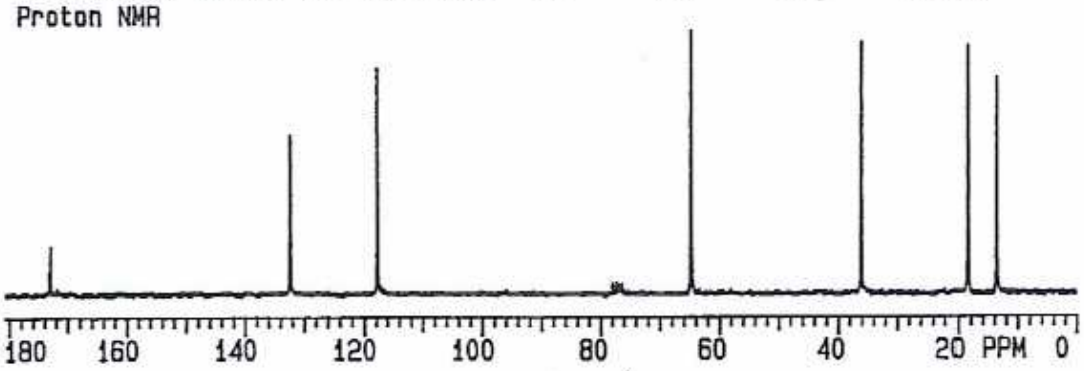

Carbon 13 NMR

6